Le Chemin Du Nombre 6

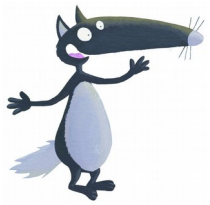	6	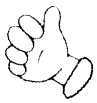	1	0	9
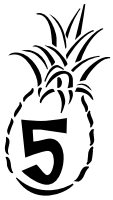	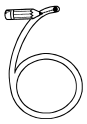	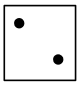	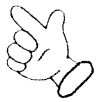	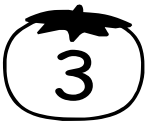	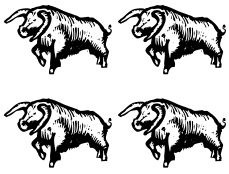
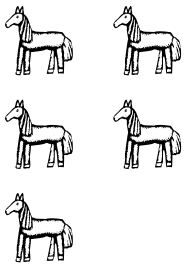	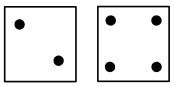	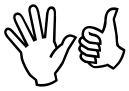	**** **	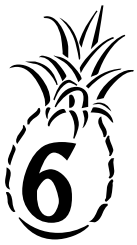	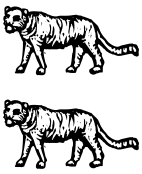
1	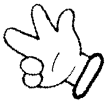	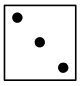	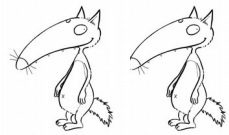		8
un	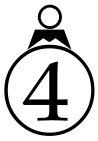	5	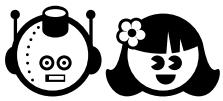	six	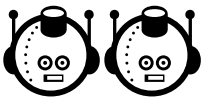
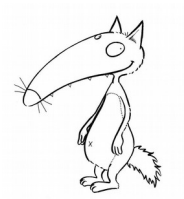	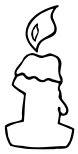	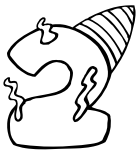	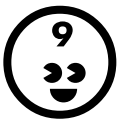	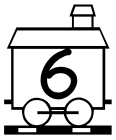	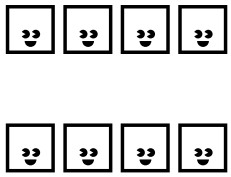
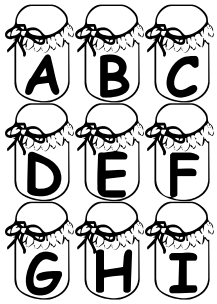	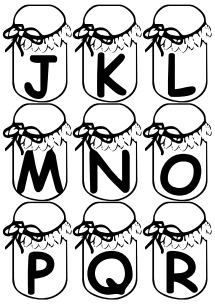	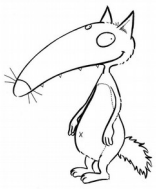	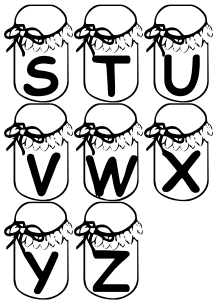	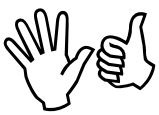	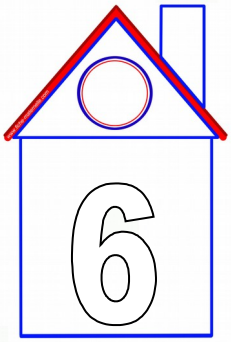

Le loup doit rejoindre sa maison des 6.

Trace son chemin en ne passant que sur les 6.